Name:_____

Organic I Lecture
Spring 2011
Quiz #6
(10 points)

1.

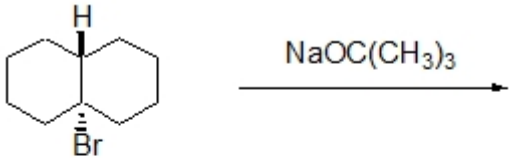

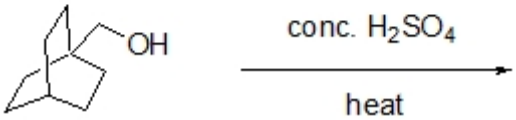

Draw a structure for the major product of each reaction below. (4 points, problem 7-39b and problem 7-56)

2.

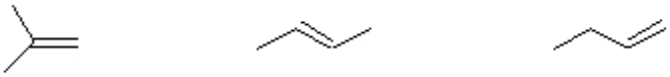

Which sequence ranks the following alkenes in order of increasing stability? (3 points)

1 **2** **3**

a) 1<2<3 b) 2<3<1 c) 3<1<2 d) 3<2<1 e) 2<1<3 f) 1<3<2

3.

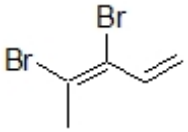

Provide a correct IUPAC name for the structure below. Include correct descriptors for stereochemistry. (3 points)